Preschool Monthly Problem

Where is Rita?

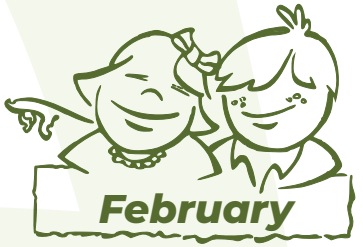

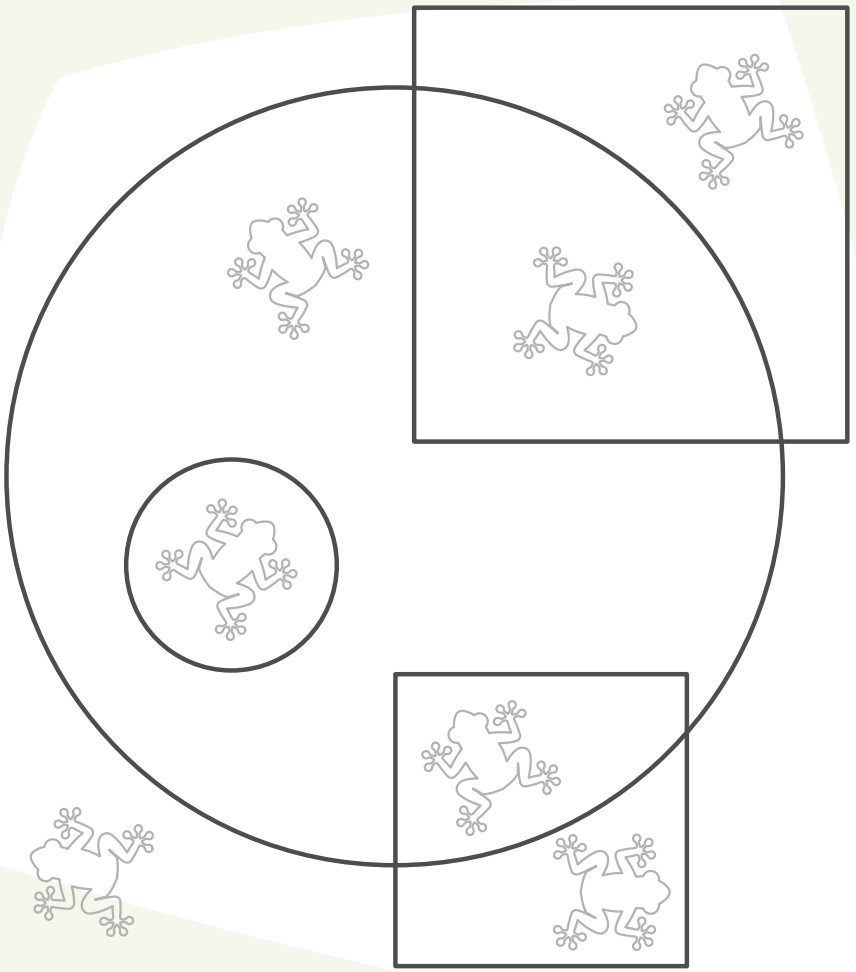

Rita the frog has gone into hiding. Find out, with the help of the clues, where she is.

Color her yellow with red spots!

- Rita is not in the small circle.
- Rita is not outside the big circle.
- Rita is inside a large figure and inside a small figure.

ColombiaAprendiendo
Proyecto Matemática Recreativa

2024

Primary Monthly Problem

Hexagon

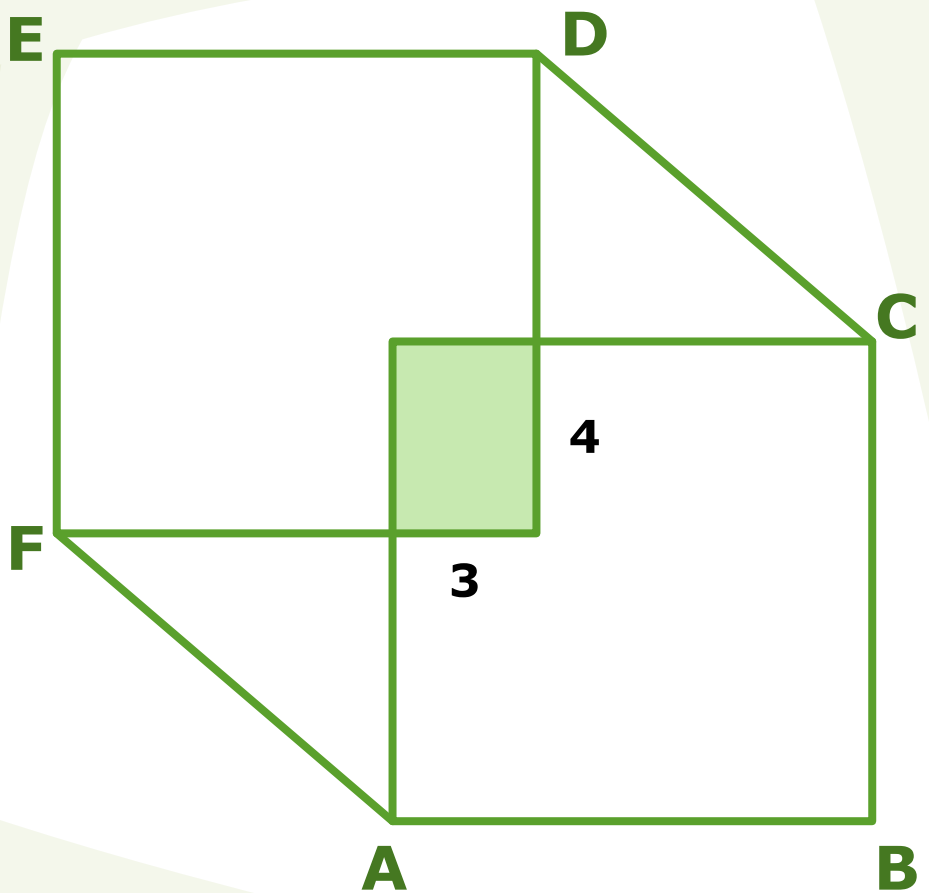

February

Two squares of side 10 cm each overlap to form the shaded rectangle with dimensions 3 cm × 4 cm.

Determine the area of the hexagon **ABCDEF**.

ColombiaAprendiendo
Proyecto Matemática Recreativa

2024

Secundary Monthly Problem

Circles

February

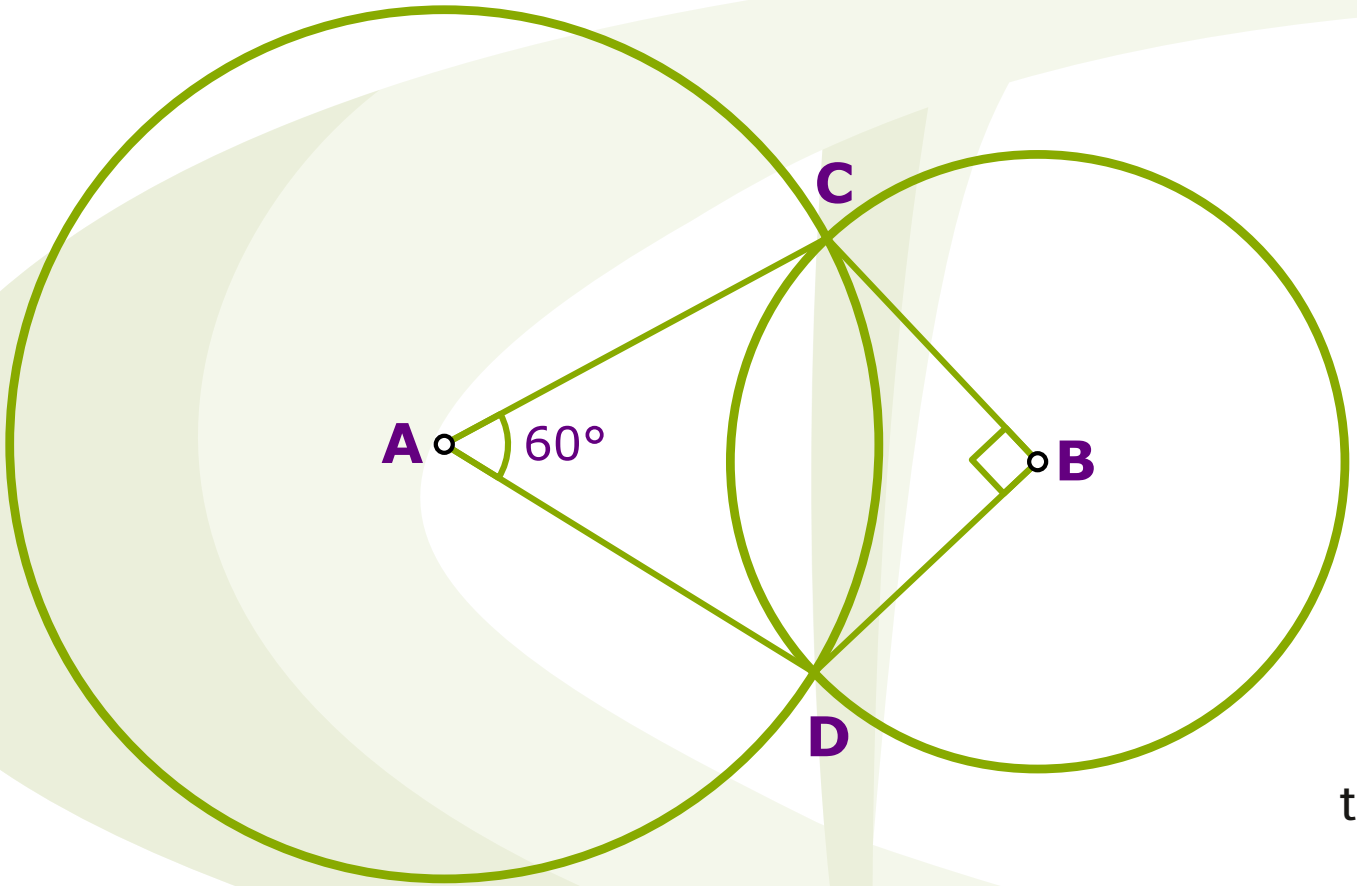

Determine the ratio of the circumference of the smaller circle to the circumference of the larger circle.

ColombiaAprendiendo
Proyecto Matemática Recreativa

2024